Name: _____ 5-a-day Higher

12th July

Corbettmaths

Factorise fully.

$36a^2 - 4y^2$

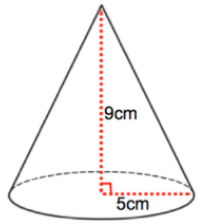

A cube has the same volume as the cone shown.
Find the side length of the cube.

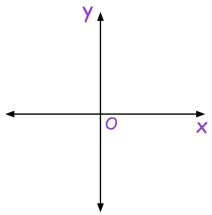

Sketch

$y = \frac{4}{x}$

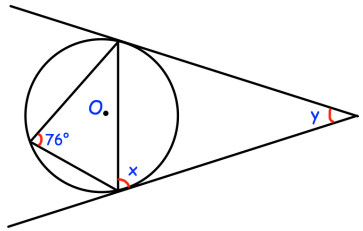

An online retailer normally sells clothes at 50% more than the cost price.
In a sale the price of all clothes are reduced until they are only 5% more than the cost price.
By what percentage of the original selling price have the price of the clothes been reduced?

Find x and y

Name: _____ 5-a-day Higher

12th July

Corbettmaths

Factorise fully.

$36a^2 - 4y^2$

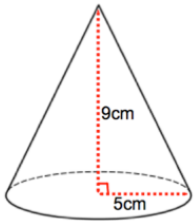

A cube has the same volume as the cone shown.
Find the side length of the cube.

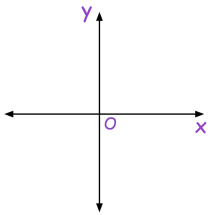

Sketch

$y = \frac{4}{x}$

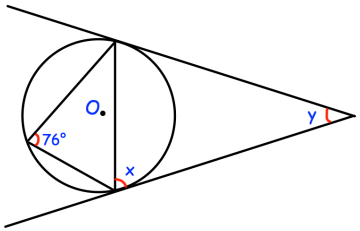

An online retailer normally sells clothes at 50% more than the cost price.
In a sale the price of all clothes are reduced until they are only 5% more than the cost price.
By what percentage of the original selling price have the price of the clothes been reduced?

Find x and y

© Corbettmaths 2017 www.corbettmaths.com