Name: _____ 5-a-day Higher

15th July

Corbettmaths

Simplify $\sqrt{180}$

Find an estimate of how many girls scored under 30 marks.

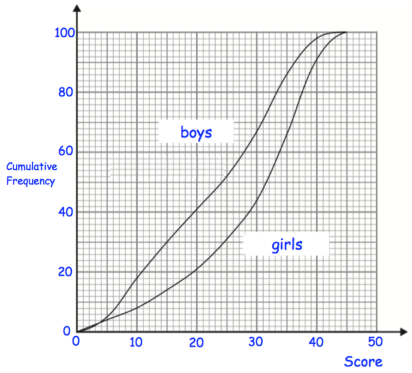

Find an estimate of the percentage of boys who scored between 20 and 40 marks

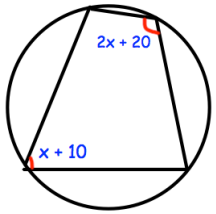

Find x.

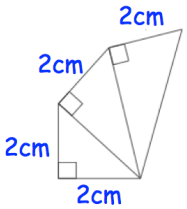

A logo is formed from 3 smaller triangles.

What is the perimeter of the logo?

Name: _____ 5-a-day Higher

15th July

Corbettmaths

Simplify $\sqrt{180}$

Find an estimate of how many girls scored under 30 marks.

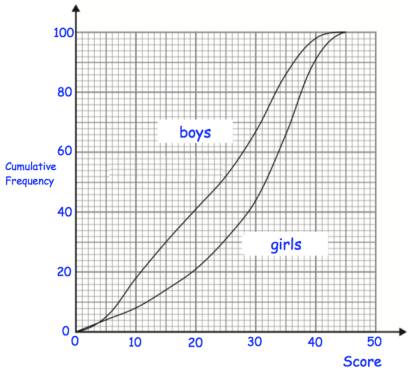

Find an estimate of the percentage of boys who scored between 20 and 40 marks

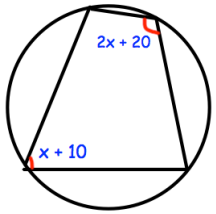

Find x.

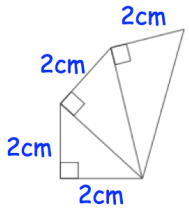

A logo is formed from 3 smaller triangles.

What is the perimeter of the logo?

© Corbettmaths 2017 www.corbettmaths.com