Name: _____ 5-a-day Higher

18th July

Corbettmaths

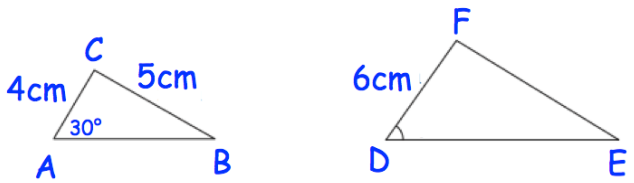

Triangles ABC and DEF are similar.

Find the length of EF	Find the size of angle EDF
What percentage of a distribution lies between the highest value and the upper quartile?	How is the interquartile range calculated?
The cost of a trip is directly proportional to the square root of the distance. The cost is £600 when the distance is 900 miles.	Find a formula connecting the cost, C, and the distance, d.
Find the cost of a 400 mile trip.	

© Corbettmaths 2016

Name: _____ 5-a-day Higher

18th July

Corbettmaths

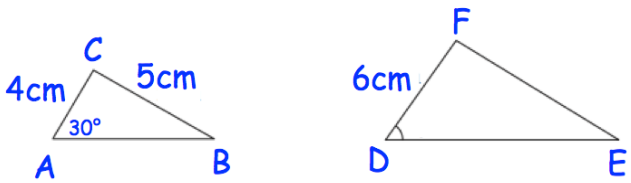

Triangles ABC and DEF are similar.

Find the length of EF	Find the size of angle EDF
What percentage of a distribution lies between the highest value and the upper quartile?	How is the interquartile range calculated?
The cost of a trip is directly proportional to the square root of the distance. The cost is £600 when the distance is 900 miles.	Find a formula connecting the cost, C, and the distance, d.
Find the cost of a 400 mile trip.	

© Corbettmaths 2016 www.corbettmaths.com