Name: _____ 5-a-day Higher

2nd July

Corbettmaths

Use the quadratic formula to solve $3x^2 + 2x - 7 = 0$

Give your solutions correct to 2 significant figures.

A block of ice loses 10% of its volume every minute.

What percentage will be left after 5 minutes?

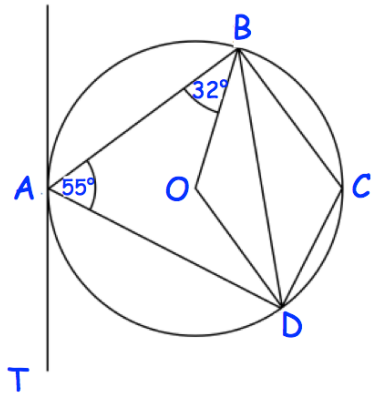

Work out angle BCD

Work out angle BOD

Work out angle OBD

© Corbettmaths 2017

Name: _____ 5-a-day Higher

2nd July

Corbettmaths

Use the quadratic formula to solve $3x^2 + 2x - 7 = 0$

Give your solutions correct to 2 significant figures.

A block of ice loses 10% of its volume every minute.

What percentage will be left after 5 minutes?

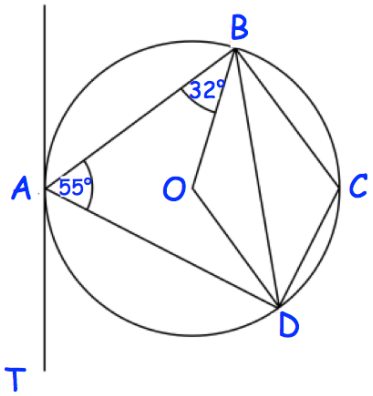

Work out angle BCD

Work out angle BOD

Work out angle OBD

© Corbettmaths 2017

www.corbettmaths.com