Name: _____ 5-a-day Numeracy

11th July

Corbettmaths

45 + 76

86 - 21

12 8 16 3 19 36

Write down the number that is 50% of 38

Write down the number that is a factor of 40

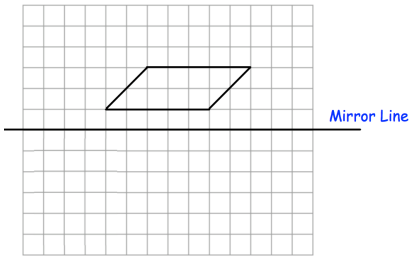

Name the shape on the grid

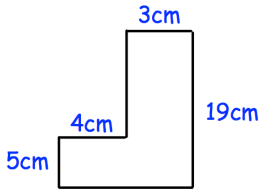

Reflect the shape in the mirror line

Find the perimeter

© Corbettmaths 2015

Name: _____ 5-a-day Numeracy

11th July

Corbettmaths

45 + 76

86 - 21

12 8 16 3 19 36

Write down the number that is 50% of 38

Write down the number that is a factor of 40

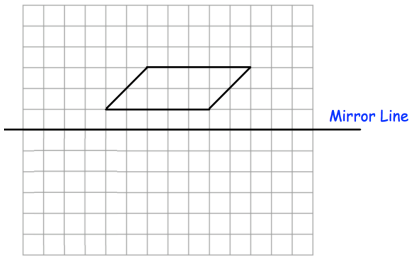

Name the shape on the grid

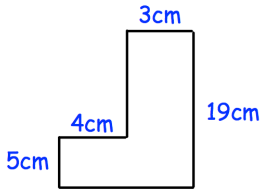

Reflect the shape in the mirror line

Find the perimeter

© Corbettmaths 2015

www.corbettmaths.com