Name: _____ 5-a-day Numeracy

**14th July**

Corbettmaths

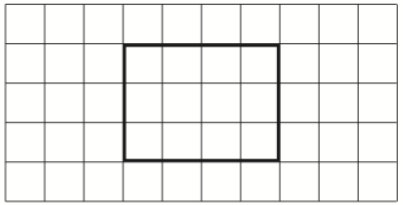

The rectangle is drawn on a centimetre grid.

Work out the perimeter

A cup costs £1.45

What is the cost of four cups?

Gary sat a test.
The test had 60 questions, each worth one mark.
He got three-quarters of the questions correct.
How many questions did Gary get correct?

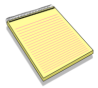

input → x 4 → output

1.5 → x 4 → ?

input → x 5 → output

? → x 5 → 1

Convert 4 metres into centimetres

Convert 8 kilometres into metres

© Corbettmaths 2015



Name: _____ 5-a-day Numeracy

**14th July**

Corbettmaths

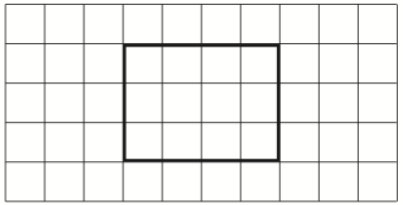

The rectangle is drawn on a centimetre grid.

Work out the perimeter

A cup costs £1.45

What is the cost of four cups?

Gary sat a test.
The test had 60 questions, each worth one mark.
He got three-quarters of the questions correct.
How many questions did Gary get correct?

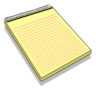

input → x 4 → output

1.5 → x 4 → ?

input → x 5 → output

? → x 5 → 1

Convert 4 metres into centimetres

Convert 8 kilometres into metres

© Corbettmaths 2015

www.corbettmaths.com