Name: _____ 5-a-day Numeracy

31st July

Corbettmaths

Round 128.4 to the nearest whole number	Round 8.72 to the nearest whole number
Mrs Pearce goes shopping at a supermarket. The bill is £102.51 but she has a voucher for £15.68 How much more does she need to pay?	
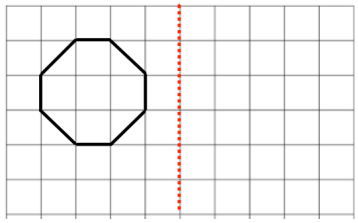	Reflect the shape in the mirror line.
1240 ÷ 20	60 x 70
Regular Packet 8 burgers 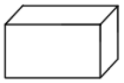 £1.59 Large Packet 24 burgers 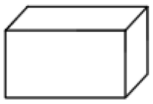 £4.79	Which is better value for money?

Name: _____ 5-a-day Numeracy

31st July

Corbettmaths

Round 128.4 to the nearest whole number	Round 8.72 to the nearest whole number
Mrs Pearce goes shopping at a supermarket. The bill is £102.51 but she has a voucher for £15.68 How much more does she need to pay?	
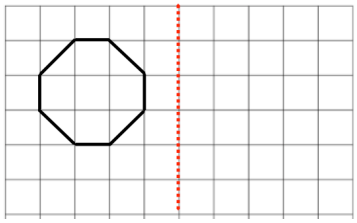	Reflect the shape in the mirror line.
1240 ÷ 20	60 x 70
Regular Packet 8 burgers 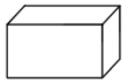 £1.59 Large Packet 24 burgers 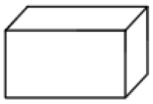 £4.79	Which is better value for money?

© Corbettmaths 2015 www.corbettmaths.com