Name: _____ 5-a-day Foundation

21st November

Corbettmaths

Simplify a + a + a + a + a

Simplify 4m + 6p - 3m + 4p

Write down the next term in this sequence.

2 6 18 54 .....

Write down the next term in this sequence.

a 2a + 1 3a + 2 4a + 3 .....

Estimate the value of

$$\frac{908}{2.03}$$

The pie chart shows the holiday destinations of 60 people.

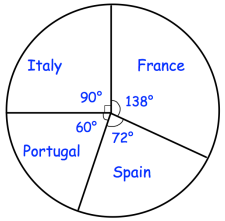

Draw a bar chart to represent this information.

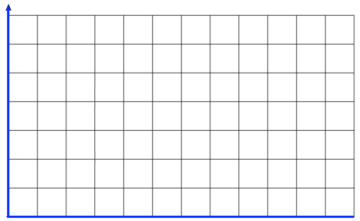

Name: _____ 5-a-day Foundation

21st November

Corbettmaths

Simplify a + a + a + a + a

Simplify 4m + 6p - 3m + 4p

Write down the next term in this sequence.

2 6 18 54 .....

Write down the next term in this sequence.

a 2a + 1 3a + 2 4a + 3 .....

Estimate the value of

$$\frac{908}{2.03}$$

The pie chart shows the holiday destinations of 60 people.

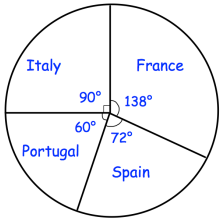

Draw a bar chart to represent this information.

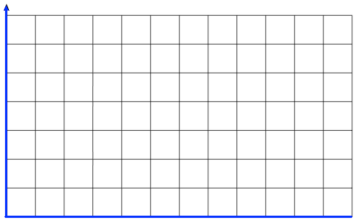