Name: _____ 5-a-day Foundation

30th November

Corbettmaths

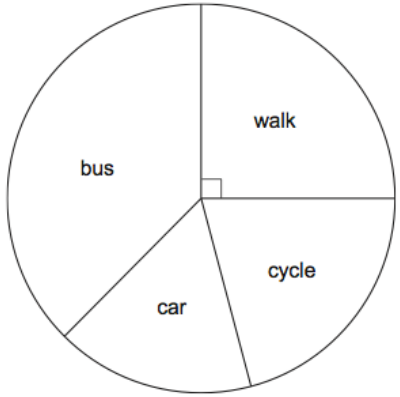

What is the least popular way for students to travel to school?

50 students walk to school.

How many students go to the school in total?

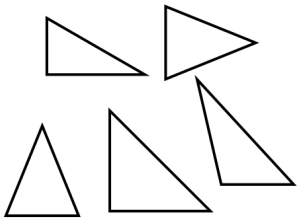

Tick the triangles that are congruent.

Factorise

$8x - 12$

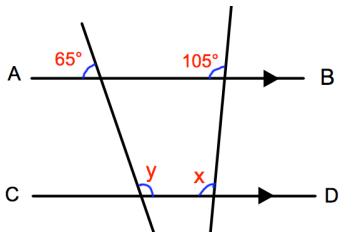

Work out the size of the angle marked x.
Give a reason for your answer.

© Corbettmaths 2015

Name: _____ 5-a-day Foundation

30th November

Corbettmaths

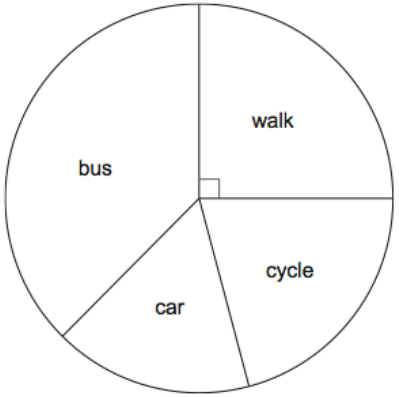

What is the least popular way for students to travel to school?

50 students walk to school.

How many students go to the school in total?

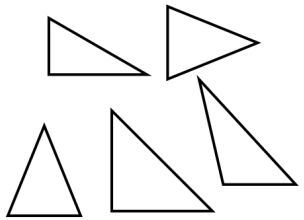

Tick the triangles that are congruent.

Factorise

$8x - 12$

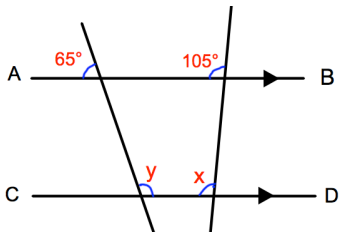

Work out the size of the angle marked x.
Give a reason for your answer.

© Corbettmaths 2015 www.corbettmaths.com