Name: _____ 5-a-day Foundation

4th November

Corbettmaths

Jason and Gary think of two different numbers.
The midpoint of the two numbers is 23.
Jason says his number is 9.

What number is Gary thinking of?

$4^2 + 2^3$

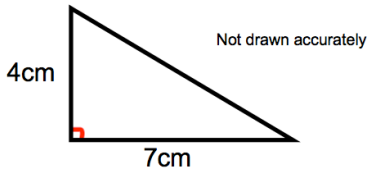

Work out the area of the right-angled triangle.

Write the following in order, from lightest to heaviest.

3kg 400g 0.5 tonnes 0.2kg

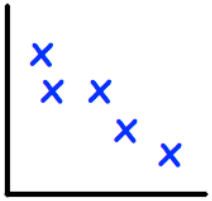

What type of correlation is shown?

© Corbettmaths 2015

Name: _____ 5-a-day Foundation

4th November

Corbettmaths

Jason and Gary think of two different numbers.
The midpoint of the two numbers is 23.
Jason says his number is 9.

What number is Gary thinking of?

$4^2 + 2^3$

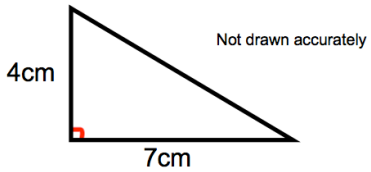

Work out the area of the right-angled triangle.

Write the following in order, from lightest to heaviest.

3kg 400g 0.5 tonnes 0.2kg

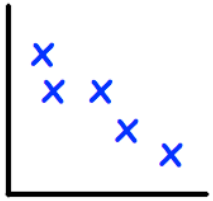

What type of correlation is shown?

© Corbettmaths 2015

www.corbettmaths.com