Name: _____ 5-a-day Foundation

9th November

Corbettmaths

6 4 2 9 11 11

(a) What is the median?

(b) What is the mode?

(c) What is the range?

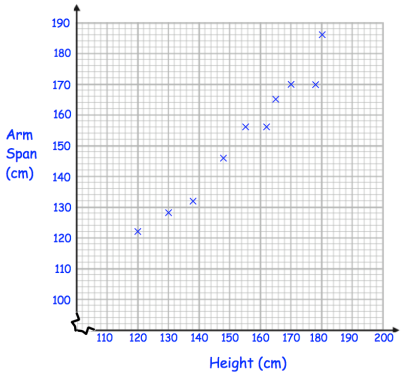

Describe the relationship shown.

Another student has a height of 150cm.

Estimate the arm span of this student.

Simplify 6x + 2y - 3x + 7y

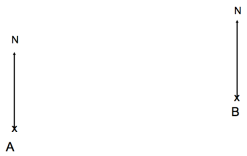

What is the bearing of B from A?

© Corbettmaths 2015

Name: _____ 5-a-day Foundation

9th November

Corbettmaths

6 4 2 9 11 11

(a) What is the median?

(b) What is the mode?

(c) What is the range?

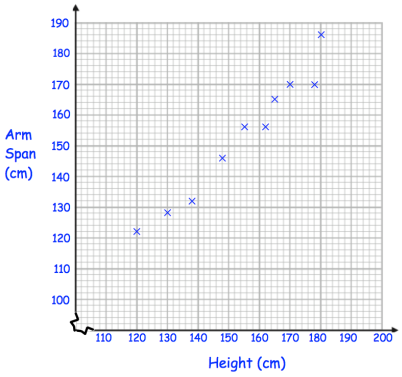

Describe the relationship shown.

Another student has a height of 150cm.

Estimate the arm span of this student.

Simplify 6x + 2y - 3x + 7y

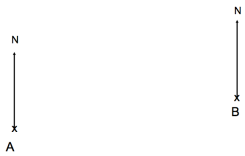

What is the bearing of B from A?

© Corbettmaths 2015

www.corbettmaths.com