Name: _____ 5-a-day Foundation Plus

15th September

Corbettmaths

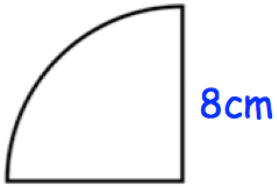

The bearing of A from B is 098°, find the bearing of B from A.

Calculate the area.
Give your answer in terms of π

Work out the LCM of 28 and 42

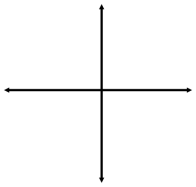

Sketch $y = x^3$

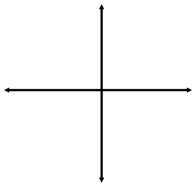

Sketch $y = -x^3$

A full box holds 50 CDs to the nearest 10.

What is the greatest number of CDs that 8 boxes would hold?

© Corbettmaths 2015

Name: _____ 5-a-day Foundation Plus

15th September

Corbettmaths

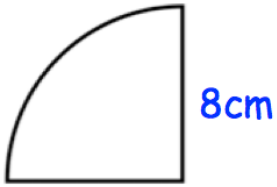

The bearing of A from B is 098°, find the bearing of B from A.

Calculate the area.
Give your answer in terms of π

Work out the LCM of 28 and 42

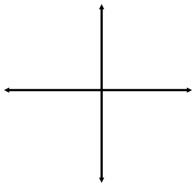

Sketch $y = x^3$

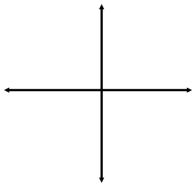

Sketch $y = -x^3$

A full box holds 50 CDs to the nearest 10.

What is the greatest number of CDs that 8 boxes would hold?

© Corbettmaths 2015

www.corbettmaths.com