Name: _____ 5-a-day Numeracy

22nd October

Corbettmaths

List the first ten prime numbers.	Write down all the factors of 50.
Here is a regular decagon Work out the perimeter of the decagon	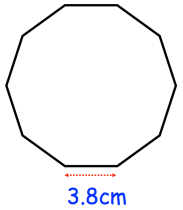
Write down the next two terms in this sequence 125 137 149 ___ ___	
Work out 10% of £5.	
Convert 900 centimetres into metres.	Convert 500 millimetres into centimetres.

Name: _____ 5-a-day Numeracy

22nd October

Corbettmaths

List the first ten prime numbers.	Write down all the factors of 50.
Here is a regular decagon Work out the perimeter of the decagon	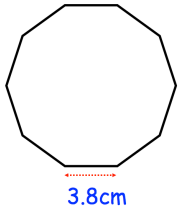
Write down the next two terms in this sequence 125 137 149 ___ ___	
Work out 10% of £5.	
Convert 900 centimetres into metres.	Convert 500 millimetres into centimetres.