Name: _____ 5-a-day Numeracy

11th March

Corbettmaths

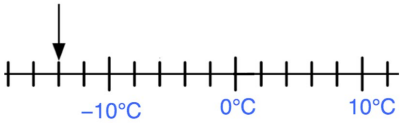

What temperature is shown by the arrow?

A scarf costs £7

Hannah buys four scarves and pays with a £50 note.

How much change does she get?

Write 25% as a fraction

Write 25% as a decimal

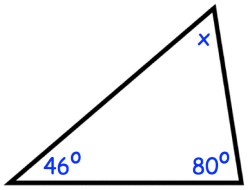

Find the size of the missing angle

Tina says "When you multiply an odd number and an even number together, you will always get an odd number."

Is Tina correct?

© Corbettmaths 2015

Name: _____ 5-a-day Numeracy

11th March

Corbettmaths

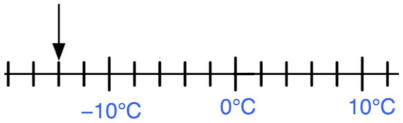

What temperature is shown by the arrow?

A scarf costs £7

Hannah buys four scarves and pays with a £50 note.

How much change does she get?

Write 25% as a fraction

Write 25% as a decimal

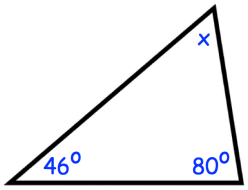

Find the size of the missing angle

Tina says "When you multiply an odd number and an even number together, you will always get an odd number."

Is Tina correct?

© Corbettmaths 2015 www.corbettmaths.com