Name:

Exam Style Questions

Cost per Metre

Corbettmaths

Equipment needed: Pen, Calculator

Guidance

1. Read each question carefully before you begin answering it.
2. Check your answers seem right.
3. Always show your workings

Video Tutorial

www.corbettmaths.com/contents

Video 400m

Answers and Video Solutions

© Corbettmaths 2023

1. String costs 40p per metre.

Work out the cost of 6 metres of string.

.....

(2)

---

2. Adil wants to buy 14 metres of ribbon.

The ribbon costs £1.79 per metre.

Work out the total cost of the ribbon.

.....

(2)

---

3. Henry bought 12 metres of guttering for £78.72

Work out the cost per metre for the guttering.

.....

(2)

© Corbettmaths 2023

4. Electrical wire costs £3 per metre.

Sonny bought some electrical wire and paid £49.50

How much electrical wire did Sonny buy?

.....m

(2)

---

5. Harris bought the following items from a shop.

5 metres of fabric at £4.75 per metre.

3 packets of felt pens at £6 each.

4 bottles of PVA glue at £4.50 each.

Work out the total price of the items.

.....

(3)

© Corbettmaths 2023

6. Deborah is putting up a fence.

The fence costs £18.25 per metre.
Deborah bought 24 metres of fencing and 25 fence posts.

The total cost was £863

Work out the price of each fence post.

.....
(3)

7.

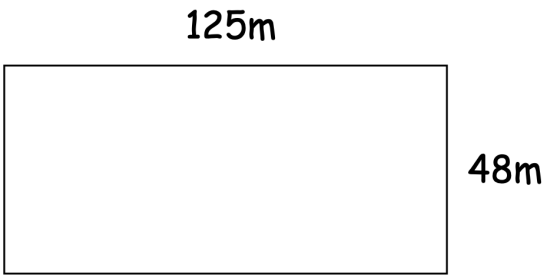

Barry has a rectangular field.

The fence costs £18.74 per metre.

Work out the total cost for the fence.

.....
(3)

© Corbettmaths 2023

8. Mr Richards pays to get some guttering installed on his shed.

The guttering costs £5.50 per metre.
He is charged £18 per hour for the work.

A total of 20m of guttering is used.
It takes two hours for the guttering to be installed.

Work out the total cost.

.....
(3)

---

9. Carolyn bought 4 old chairs for £14

She uses 2.4m of cloth at £13 per metre to recover the seat cushions.

Carolyn sold the chairs for £49 each.

Work out how much profit Carolyn made.

.....
(3)

© Corbettmaths 2023

10. Bill and Janet take part in a Swimathon.

Mrs Kelly gave them the same amount of money for each metre swam.

Bill swam 400m and Mrs Kelly gave him £16
Mrs Kelly gave Janet £52

How far did Janet swim?

.....

(3)

© Corbettmaths 2023

11.

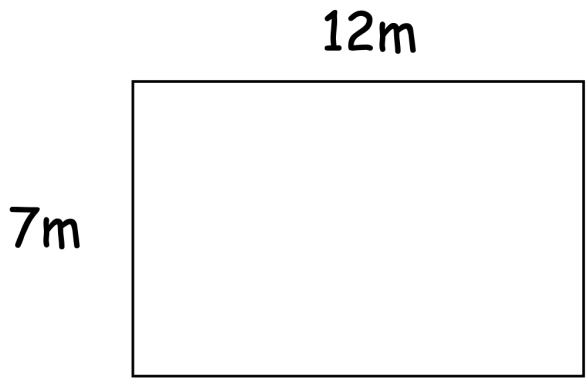

Roisin has a rectangular garden.

She wants to lay turf and put a fence around the garden.

The turf costs £7.25 per square metre.
The fence costs £15 per metre.

Work out the total cost of the turf and the fence.

.....
(5)

© Corbettmaths 2023

12.

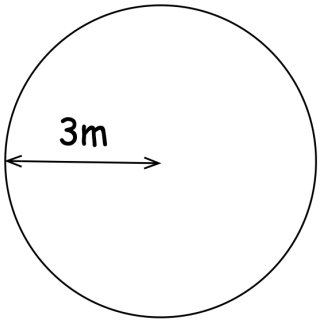

Alannah has a circular pond with radius 3m.

Alannah puts a fence around the pond.
Each metre of fencing cost £5.95

Work out the total cost of the fence.

.....
(3)

© Corbettmaths 2023

13.

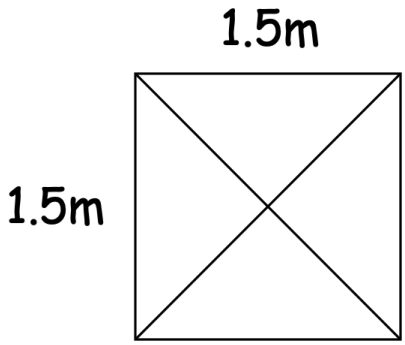

Jonah is making a metal gate for the side of his house.

The gate is a square with two diagonal supports.

Jonah will buy one piece of metal and cut it into the 6 pieces he needs.

The metal costs £35.80 per metre.
The metal can be bought in 10cm intervals.

Work out the total cost for the metal needed for the gate.

.....

(6)

© Corbettmaths 2023