Name:

Exam Style Questions

Filling Containers

Corbettmaths

Equipment needed: Ruler, Calculator, Pencil and Pen

Guidance

1. Read each question carefully before you begin answering it.
2. Check your answers seem right.
3. Always show your workings

Video Tutorial

www.corbettmaths.com/contents

Video 171b

Answers and Video Solutions

© Corbettmaths 2026

1.

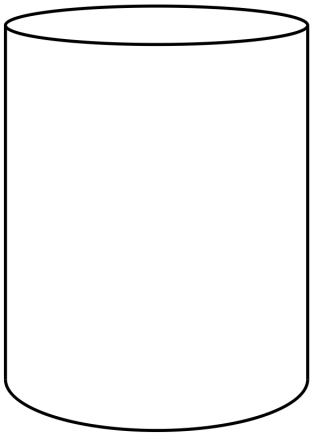

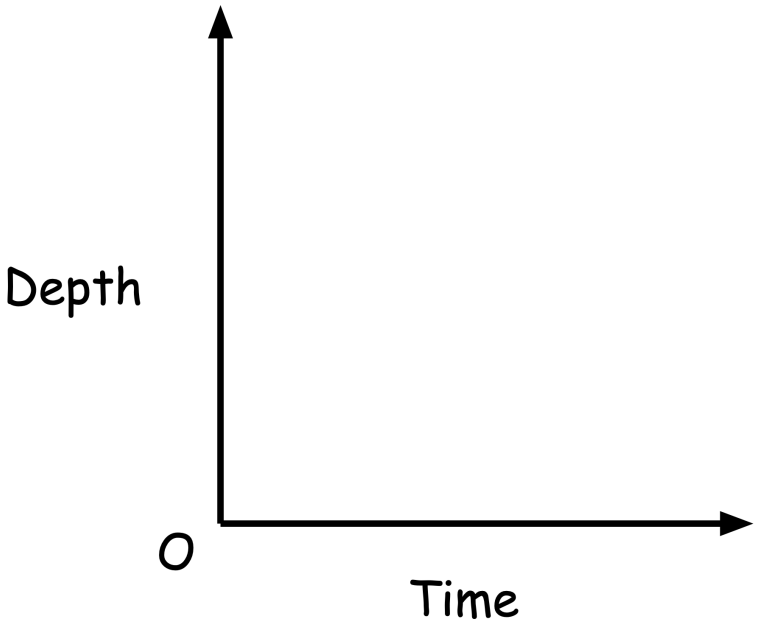

Sean has a vase.

Sean fills the vase with water at a constant rate.

Draw a graph to represent the depth of water in the vase as it is being filled.

(1)

© Corbettmaths 2026

2.

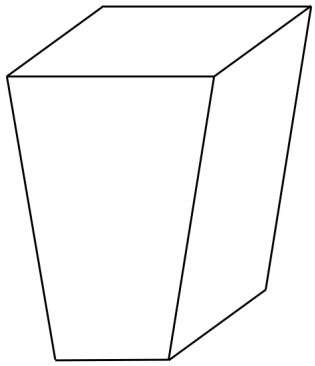

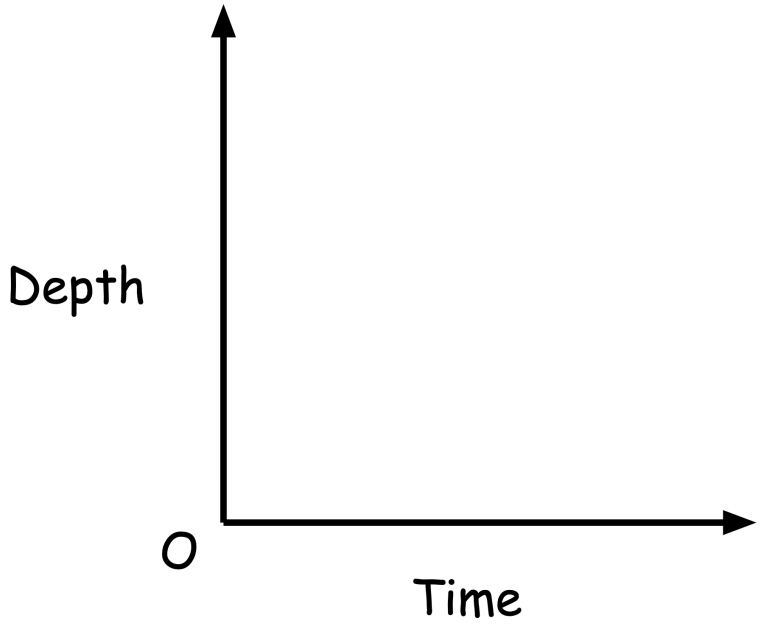

Shown below is a container.

Water is poured into the container at a steady rate.

Draw a graph to represent the depth of water in the container as it is being filled.

(1)

© Corbettmaths 2026

3. Three containers are filled with water that is poured at a constant rate.

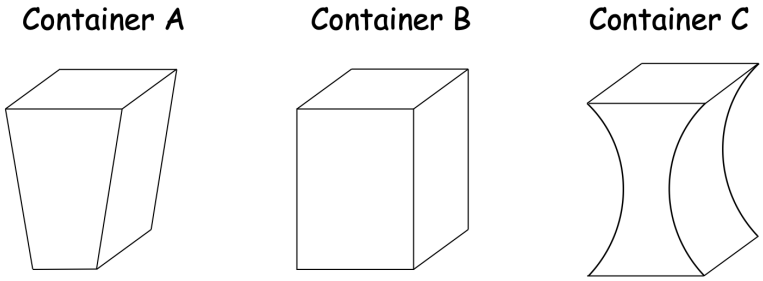

The graph shows the depth of water in one of the containers as it is filled.

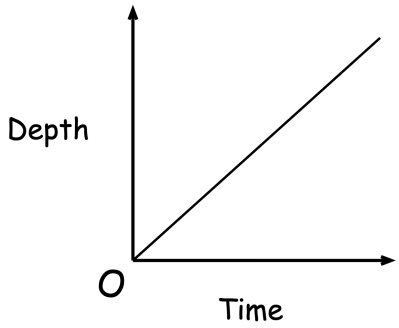

(a) Which container does the graph above represent?

Container……..

(1)

A fourth container, D, is filled with water poured at a constant rate.

Container D

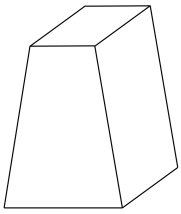

(b)

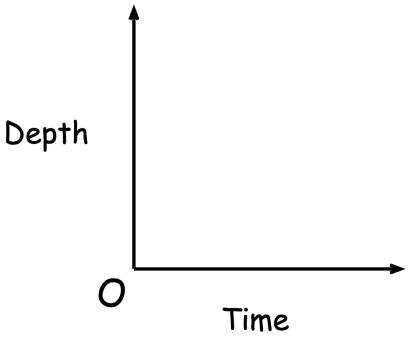

Sketch a graph to represent the depth of water in container D as it is filled.

(1)

© Corbettmaths 2026

4.

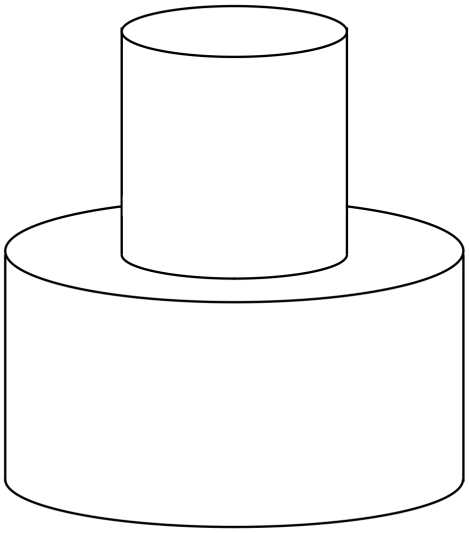

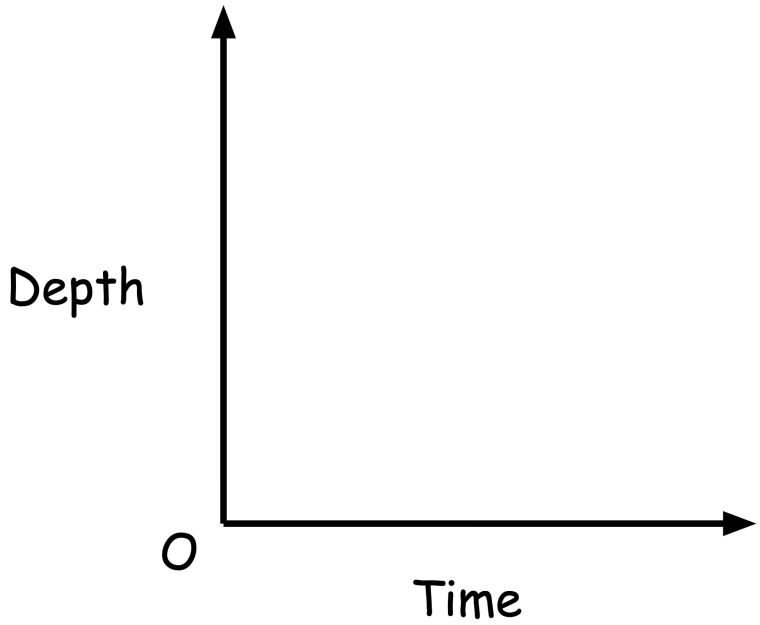

A builder installs a new oil tank.

The oil tank is filled with oil that is poured at a steady rate.

Draw a graph to represent the depth of oil in the tank as it is being filled.

(1)

© Corbettmaths 2026

5.

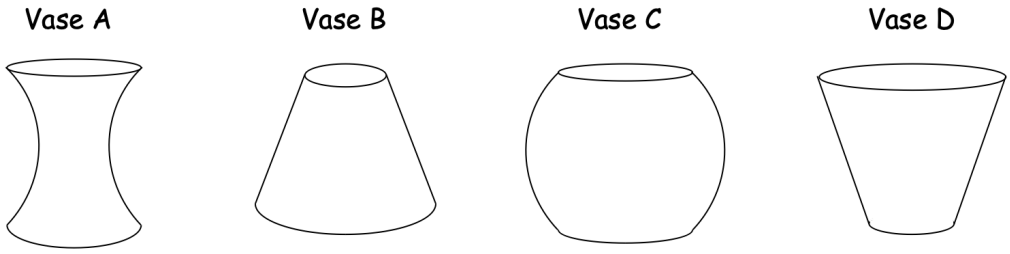

Shown below are four vases.

Each vase is filled with water that is poured in at a constant rate.

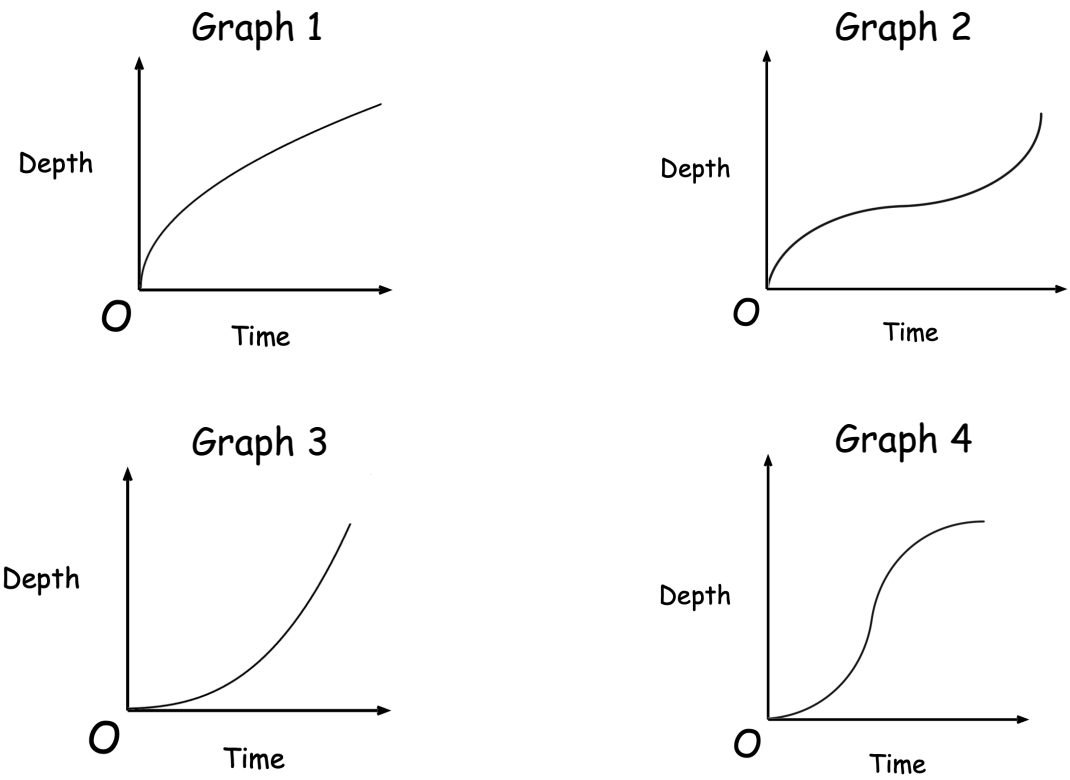

Below four graphs show the depth of water in each vase as it is being filled.

Match each vase to the correct graph.

	Graph
Vase A	
Vase B	
Vase C	
Vase D	

(2)

© Corbettmaths 2026

6.

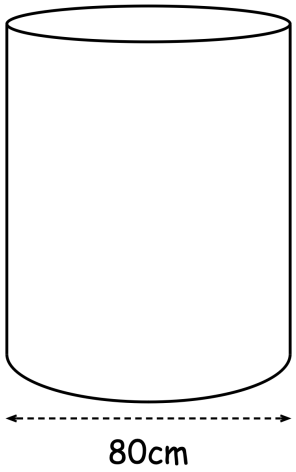

Daisy has an empty cylindrical tank with a diameter of 80cm.

Daisy starts filling the tank with water at a steady rate.
After 40 seconds, the tank is two-thirds full.

Daisy then reduces the rate at which she is filling the tank.
The tank is completely full after a further 60 seconds.

(a)

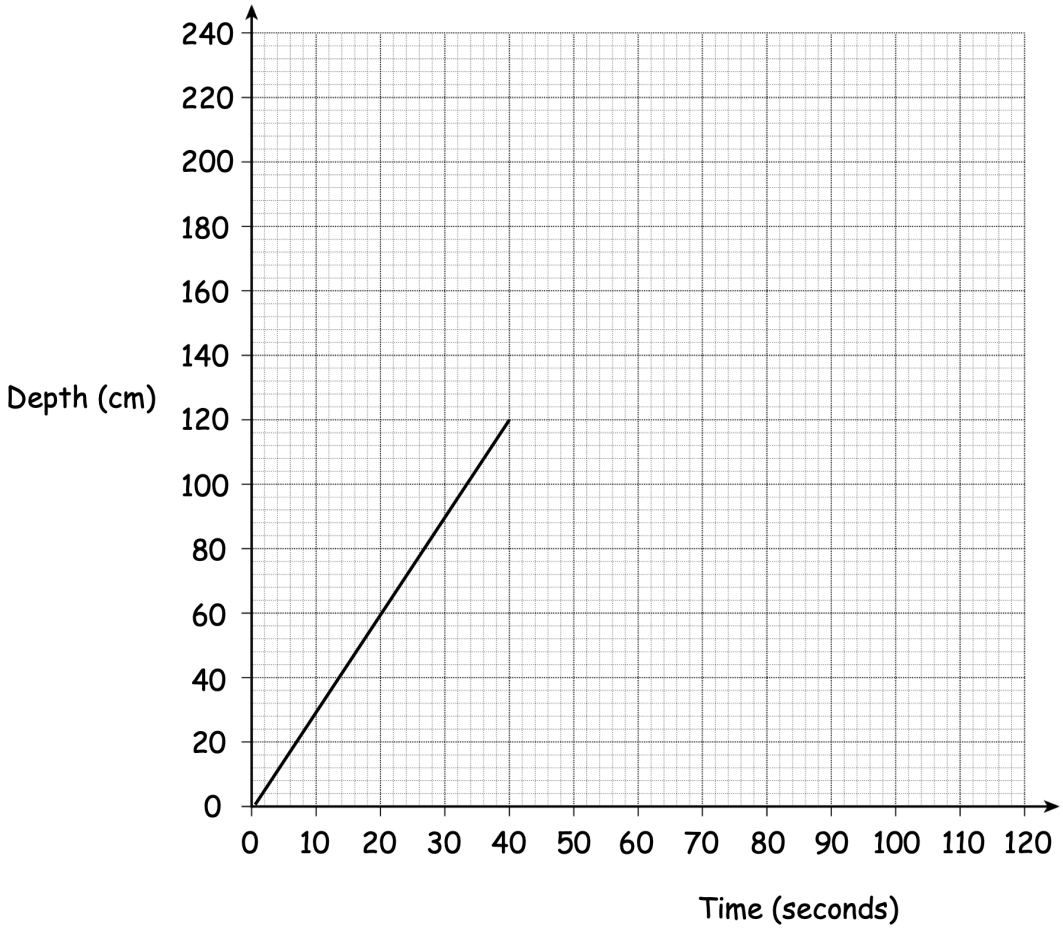

Complete the graph for the information above.

(2)

© Corbettmaths 2026

(b) Calculate the volume of water in the tank.
Give your answer in litres.

……..litres
(3)

© Corbettmaths 2026